VÄHENNYSLASKU

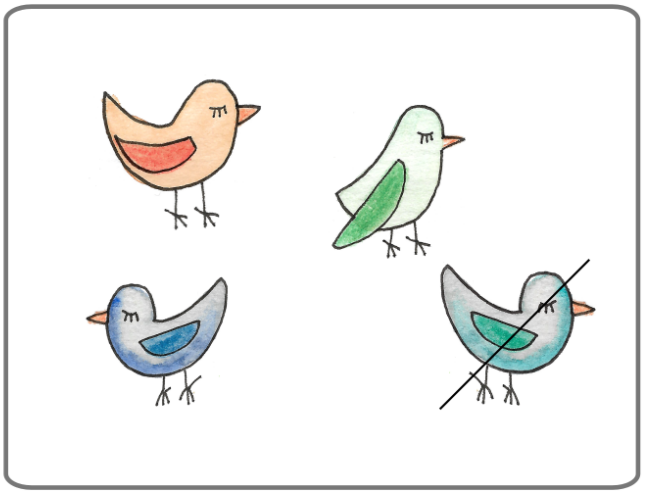

Piirrä lisää kuvia ja laske vähennyslasku.

4 - 1 = _____

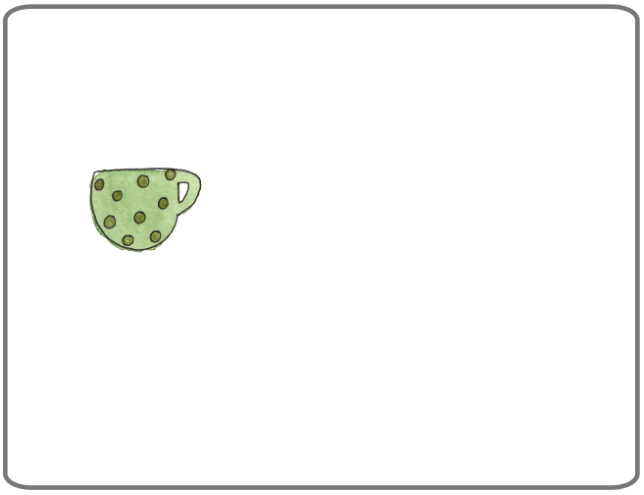

_____ - _____ = _____

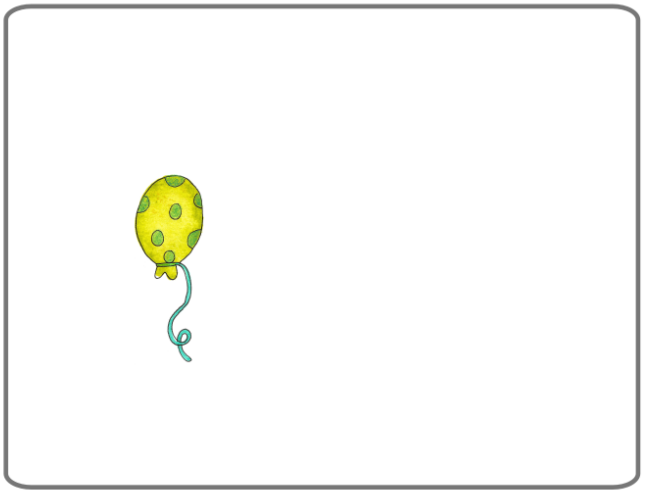

_____ - _____ = _____

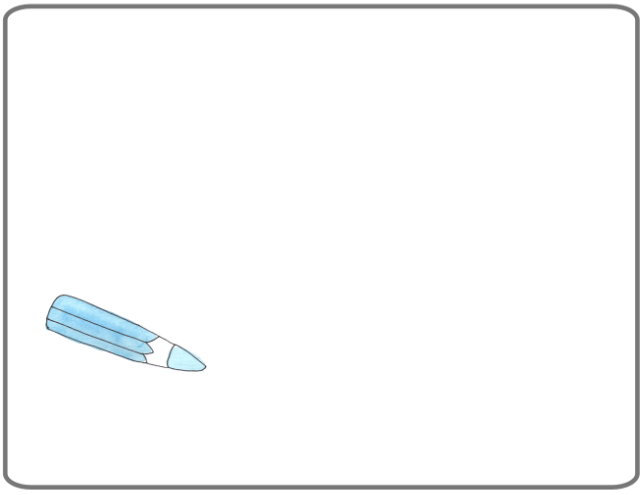

_____ - _____ = _____

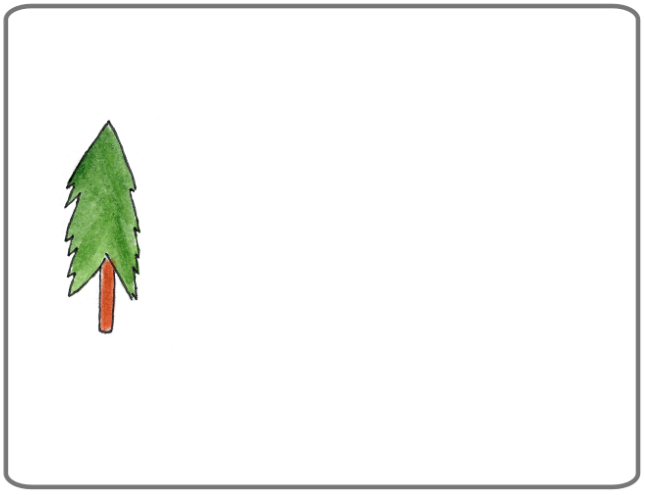

_____ - _____ = _____

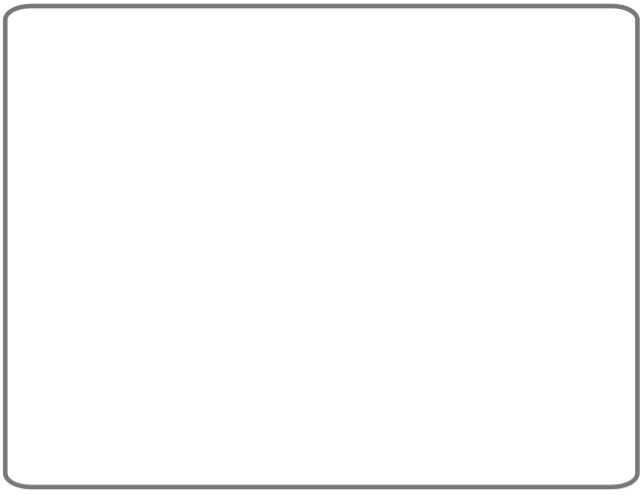

_____ - _____ = _____